Show What you Know about Math! Name_____

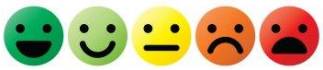

How do you feel about Math? Circle one

1) How many cats? 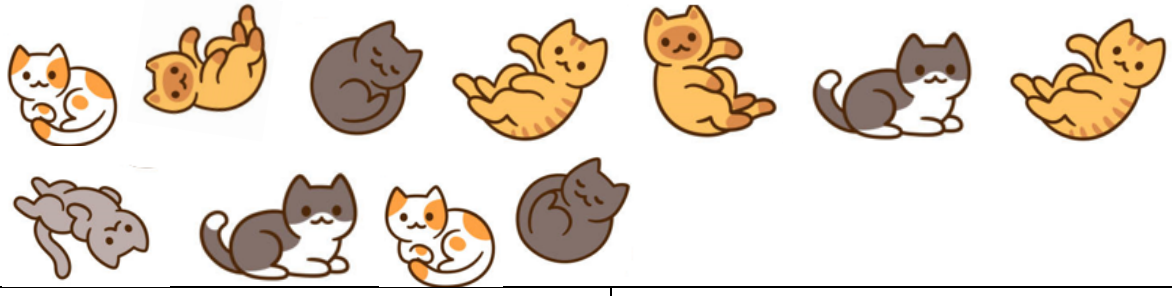	
2) What number is shown here? 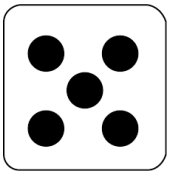	3) How many? 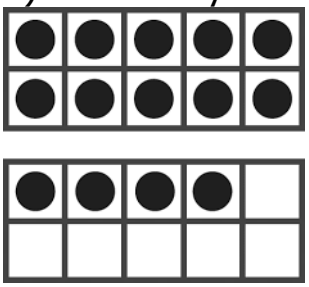
4) Draw 12 circles	5) Draw dots to represent the number 24 in these ten frames 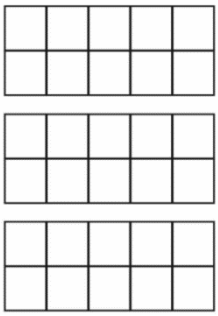

6)

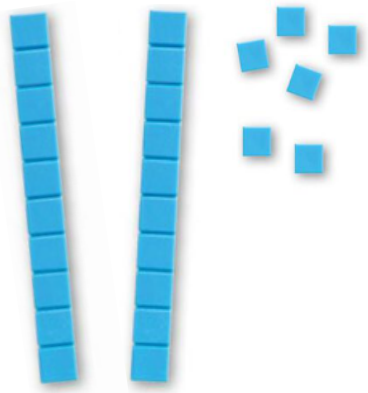

How many?

7) Write the number 13 in word form

8) Write these numbers in the blanks from lowest to highest

15 80 52 65 58

_____ _____ _____ _____ _____

9) Circle the set that has more candies

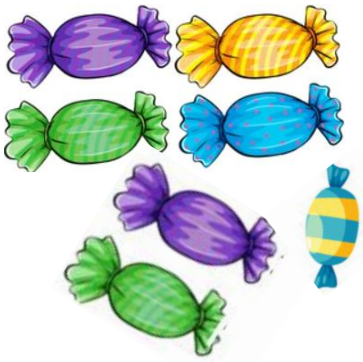

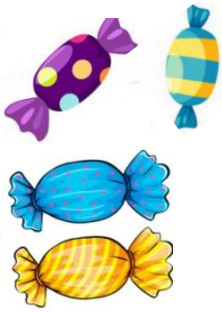

10) What number is 2 more than 11?

11) Circle the set that has fewer than 5.

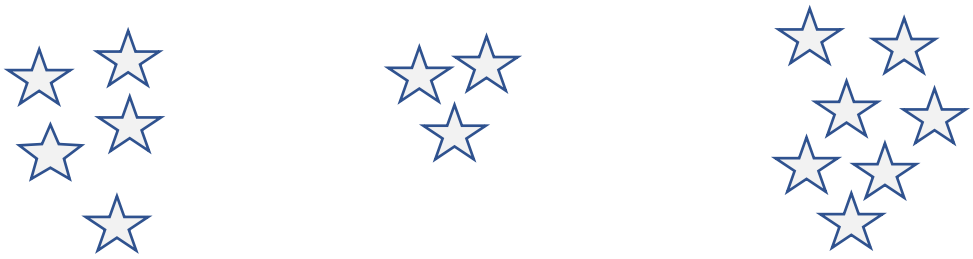

12) What number is the double of 8?

13) Circle the odd numbers

12 9 55 72 80 31

14)

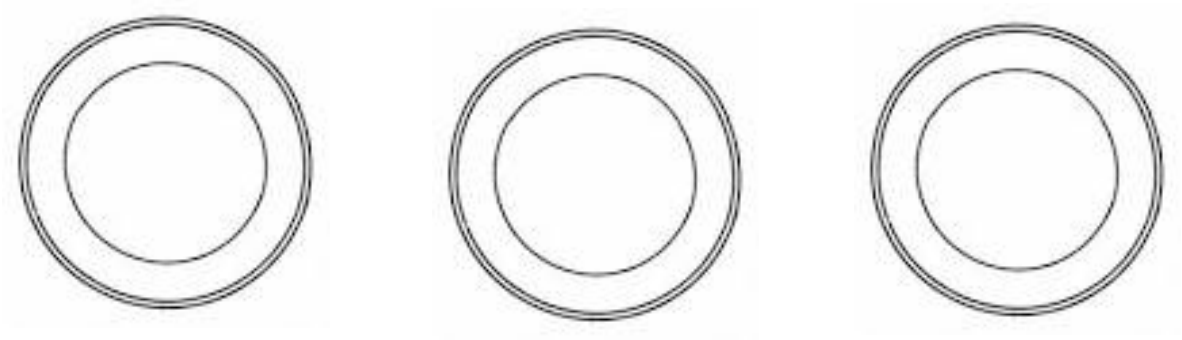

There are 12 cookies. Share them equally by drawing cookies on the plates.

15)

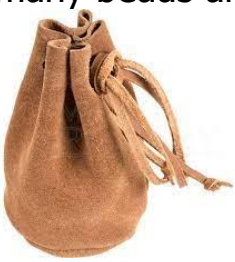

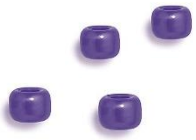

There are 16 beads in the bag, and 4 more outside the bag. How many beads all together?

16)

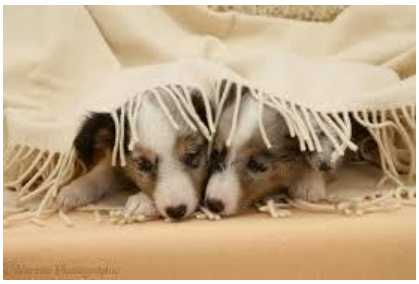

Queenie had 6 puppies. I see 2 puppies. How many more puppies are under the blanket?

17)

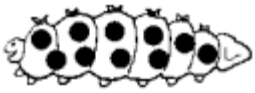

Each caterpillar has 10 spots. How many spots altogether on 4 caterpillars?

18) Fill in the blanks

2, 4, 6, _____, _____, _____

19) Fill in the blank

80, 70, 60, _____, _____, _____

20)

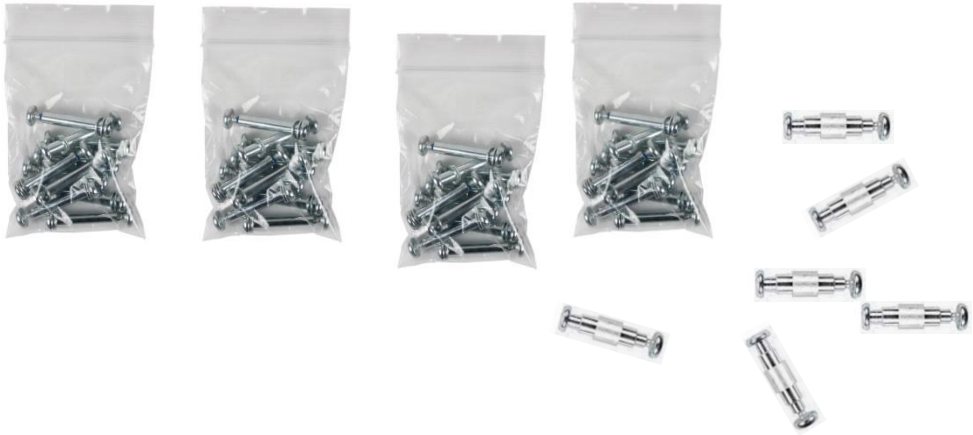

John's Aunt buys bolts. There are 10 bolts in each package, and 6 more that aren't in a package. How many bolts are there?

21) 8 + 2 =	22) 15 – 4 =
23) 52 + 13 =	24) 14 + 0 =
25) 48 + 26 =	26) 58 – 25 =

27) $\begin{array}{r} 58 \\ +\ \ 7 \\ \hline \end{array}$	28) $\begin{array}{r} 44 \\ -\ 16 \\ \hline \end{array}$
29) 32 – 14 =	30) 6 + 8 = 9 + ☐

31)

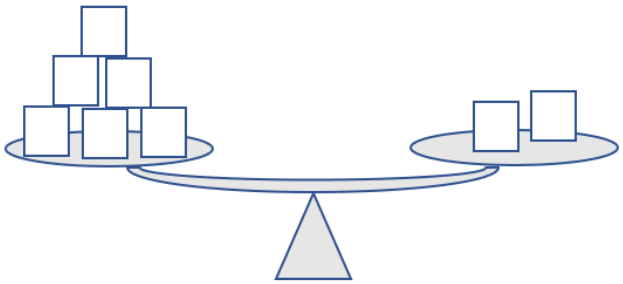

Draw blocks on the scale to make it balance

32)

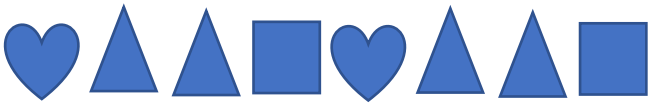

Continue the pattern

_____ _____ _____ _____

33)

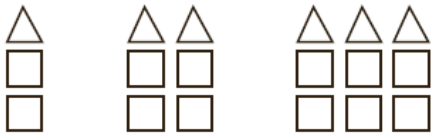

Draw the next figure in the pattern

_____

34)

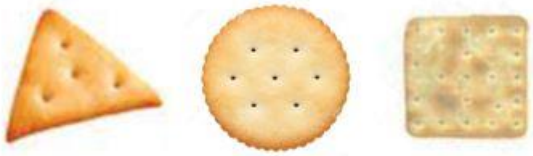

Underline the cracker shaped like a triangle